Welk schaapje ontbreekt? Zet een cirkel om het juiste cijfer

6	7		9	8 5	3 6
2		4	5	1 9	3 6
3	4	5		8 5	7 6
	6	7	8	3 5	4 9
2	3		5	8 3	1 4
1		3	4	2 5	8 7

CC BY NC ND